Measuring Missing Angles

Identify and find missing or unknown angles.

Can you correctly measure the missing angles?

Calculate or measure the missing angles in each shape.

Write your answers in the spaces provided. The first one has been done for you.
Use a protractor to measure the angles and check your calculations are correct.

***TIP:** Remember what a right-angle measures!*

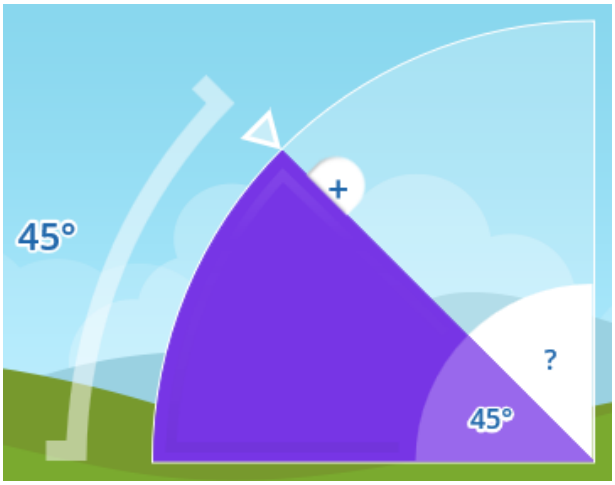

Missing Angle: **45°**

Total: **90°**

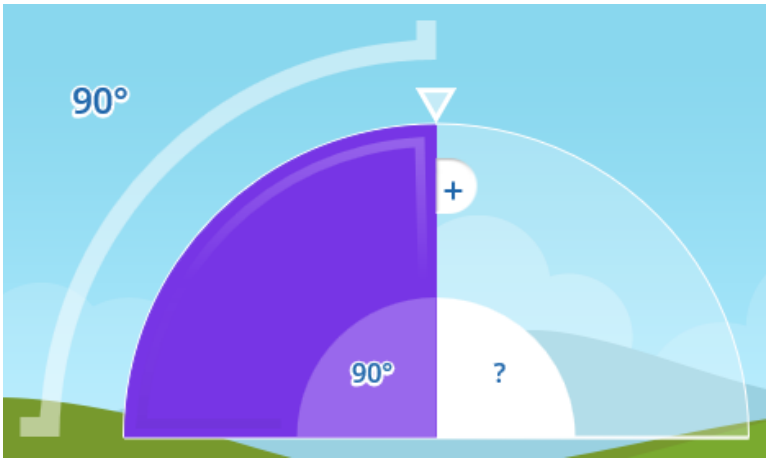

Missing Angle:

Total:

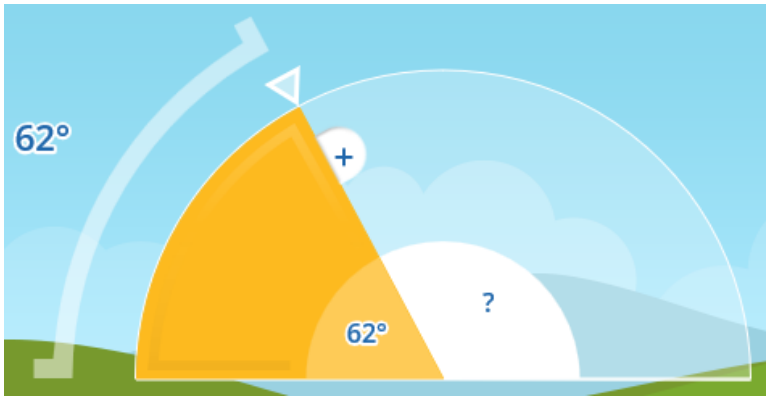

Missing Angle:

Total:

Measuring Missing Angles

Identify and find missing or unknown angles.

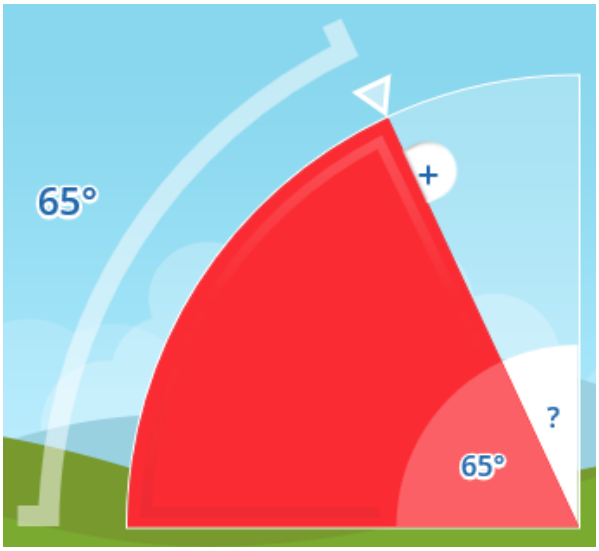

Missing Angle:

Total:

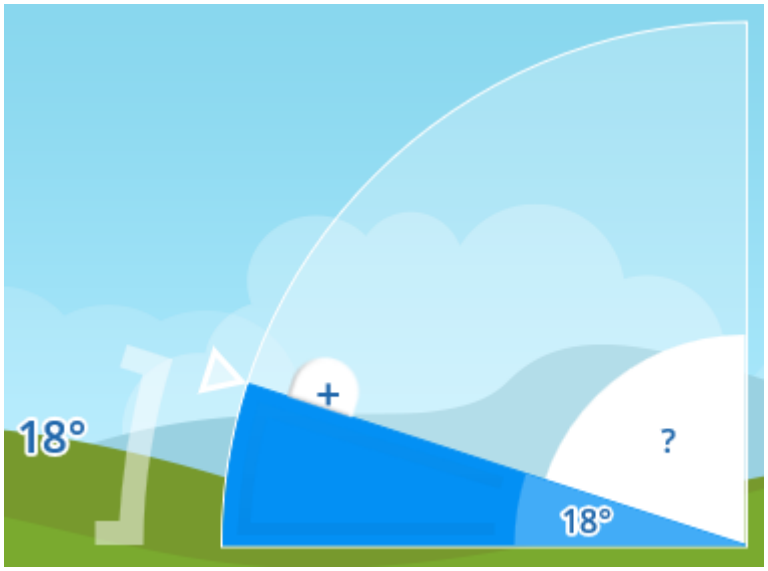

Missing Angle:

Total:

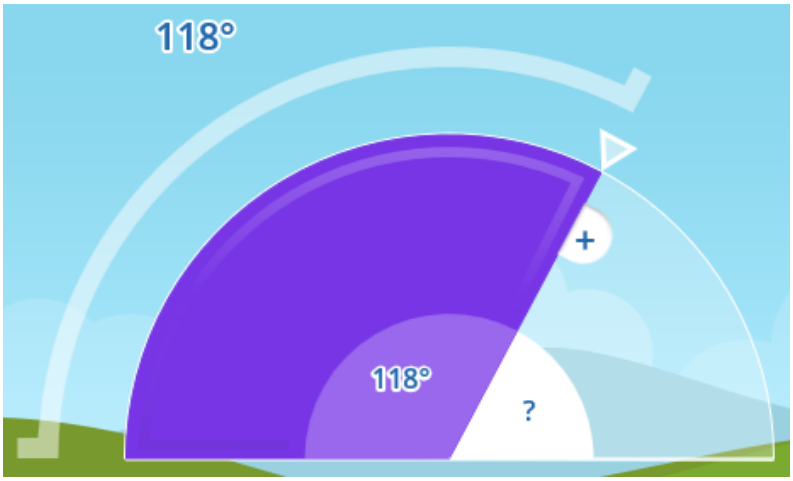

Missing Angle:

Total: